Warm-up: Parallel lines

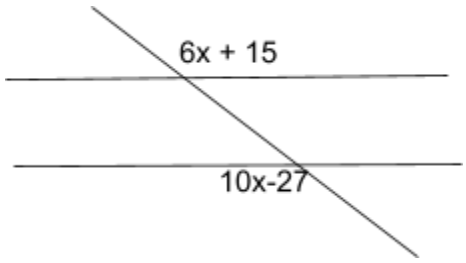

Solve for x: assume all lines that look parallel are parallel

1)

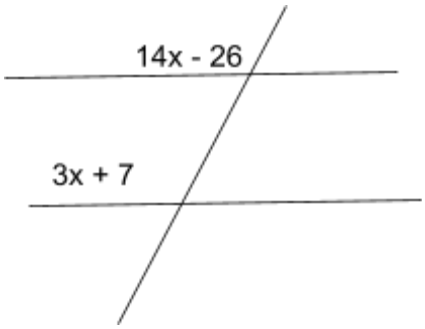

2)

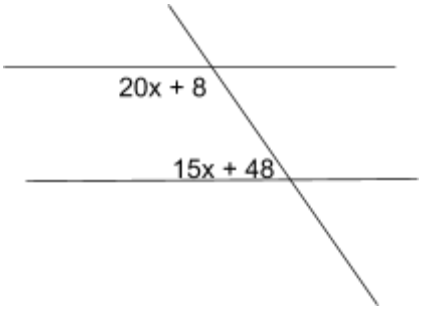

3)

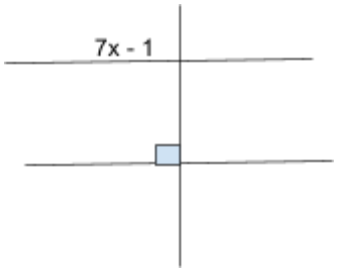

4)